Name: ----------

Surname: ----------

Student ID: ----------

Mechanical Engineering Department

Course: Strength of Materials
Time: 10 min
Instructor: Mehdi Karevan

Quiz 1- Fall 2015

1) Calculate and draw the shear force V and bending momentum diagrams of the following beams under loadings using the integration method.

A)

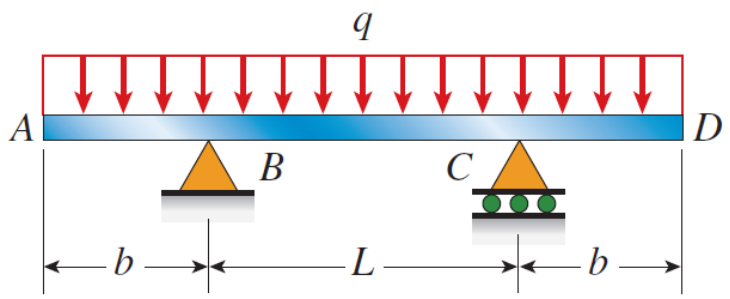

B)

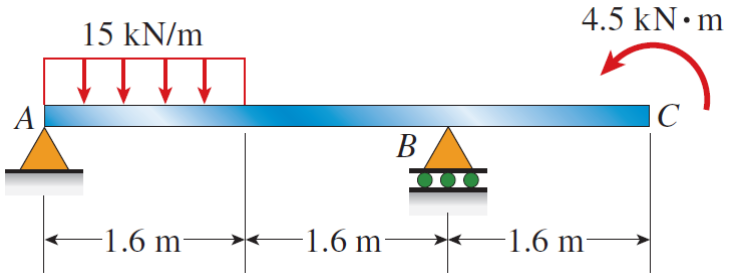

C)

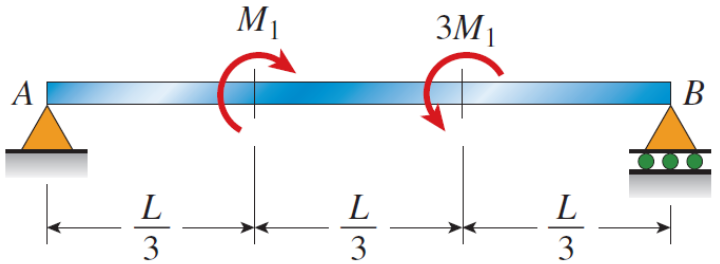

D)

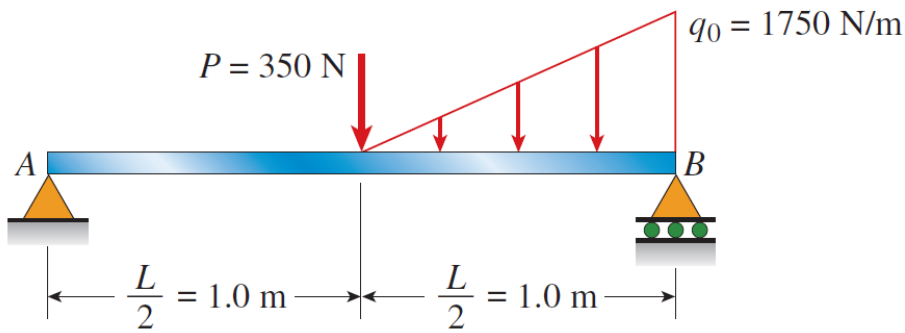
q_0 = 1750 N/m
P = 350 N
A
B
$\frac{L}{2}$ = 1.0 m
$\frac{L}{2}$ = 1.0 m

E)

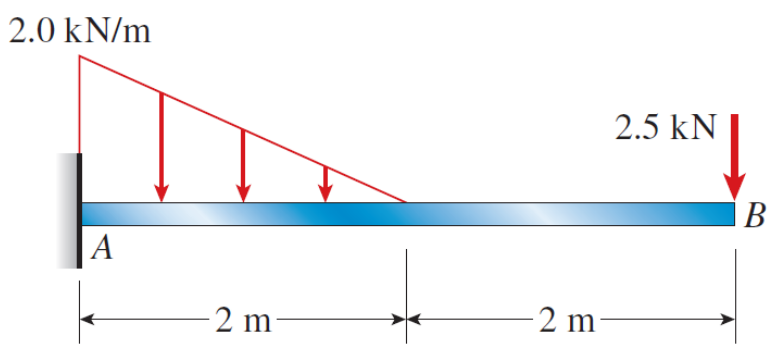
2.0 kN/m
2.5 kN
B
A
2 m
2 m

F)

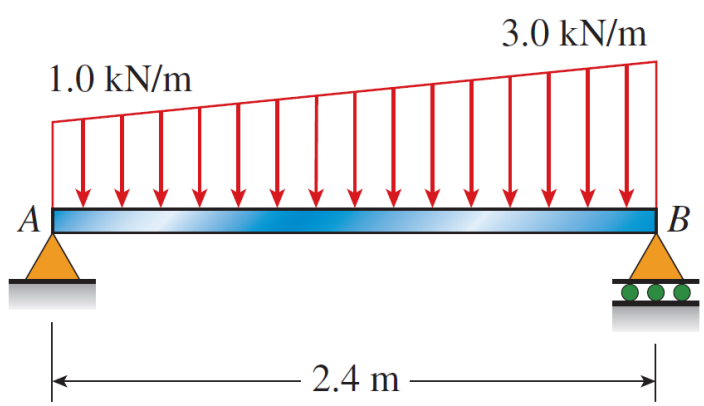
3.0 kN/m
1.0 kN/m
A
B
2.4 m